Write the time for each clock.

1) 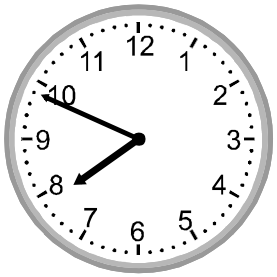

2) 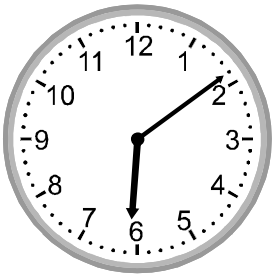

3) 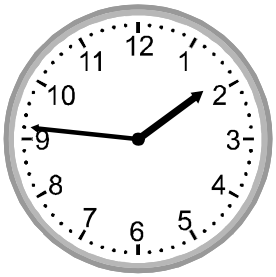

4) 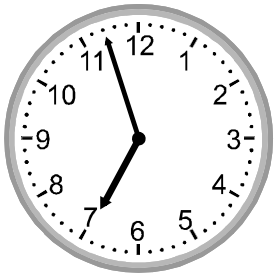

5) 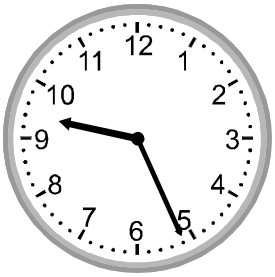

6) 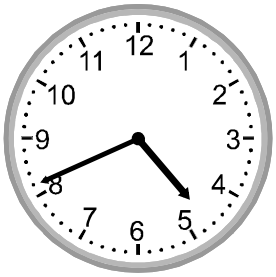

7) 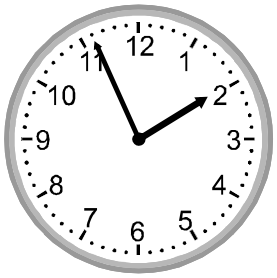

8) 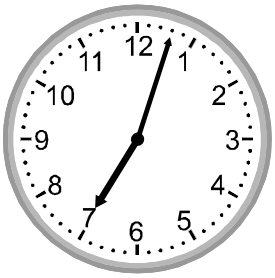

9) 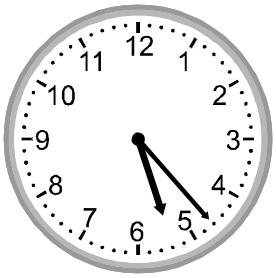

10) 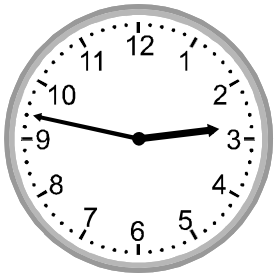

11) 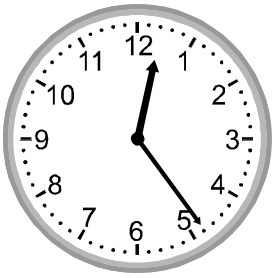

12) 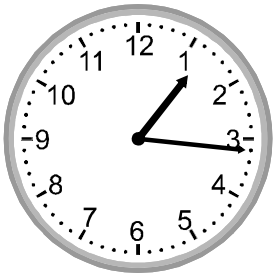

Draw the hour and minute hands for each clock.

13)
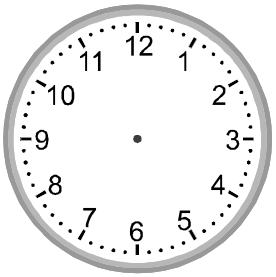
9:03

14)
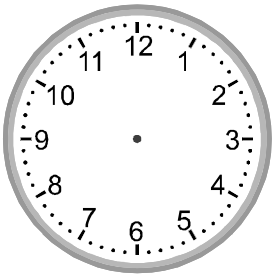
10:16

15)
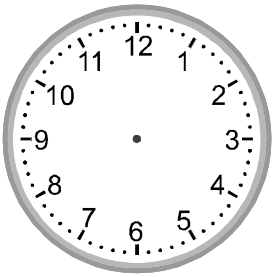
9:44

16)
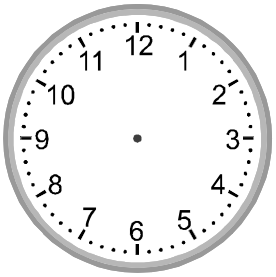
5:26

17)
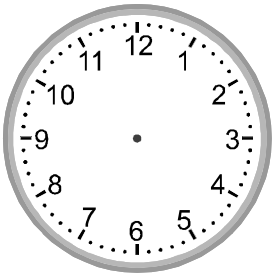
1:30

18)
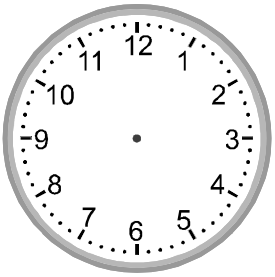
2:58

19)
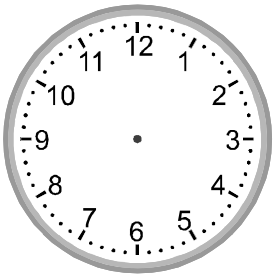
3:01

20)
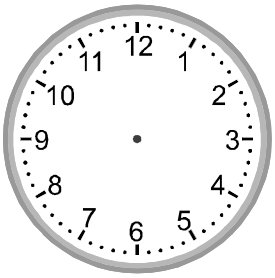
12:52

21)
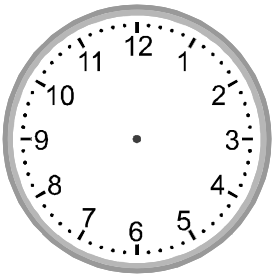
12:27

22)
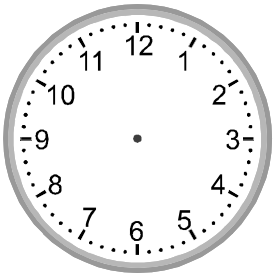
3:27

23)
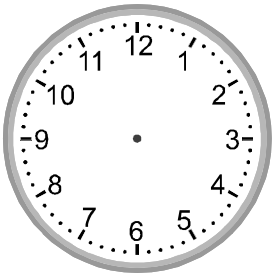
5:01

24)
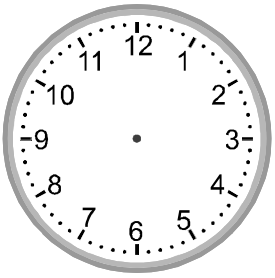
9:10