Write the time for each clock.

1) 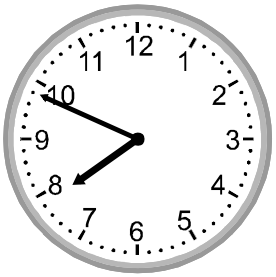

7:49

2) 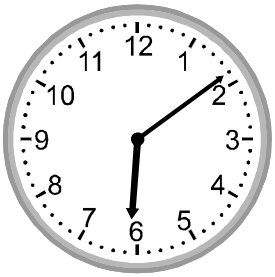

6:09

3) 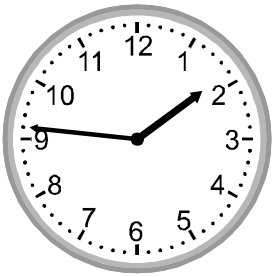

1:46

4) 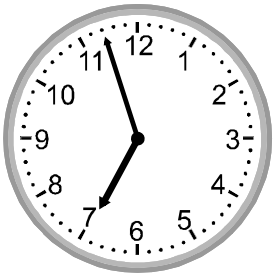

6:57

5) 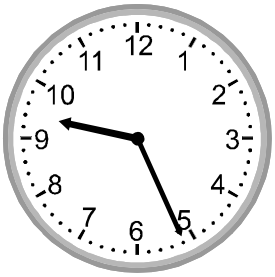

9:26

6) 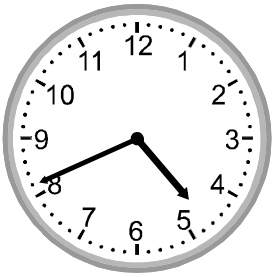

4:41

7) 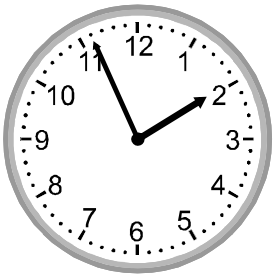

1:56

8) 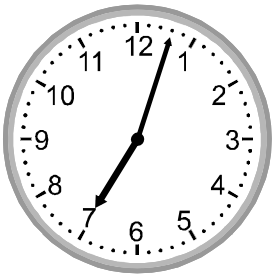

7:03

9) 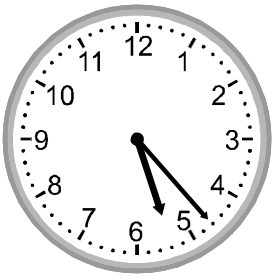

5:23

10) 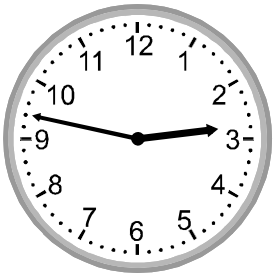

2:47

11) 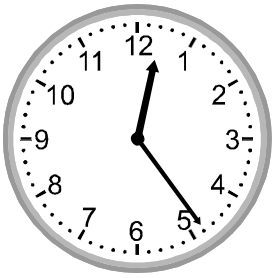

12:24

12) 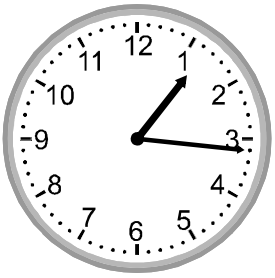

1:16

Draw the hour and minute hands for each clock.

13)
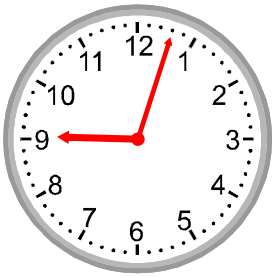
9:03

14)
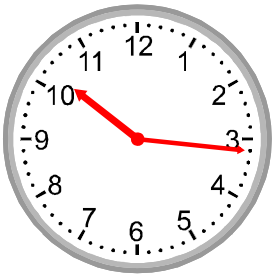
10:16

15)
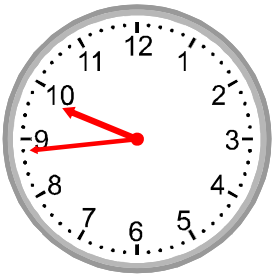
9:44

16)
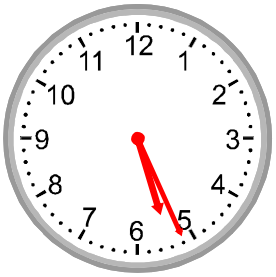
5:26

17)
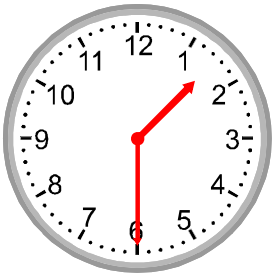
1:30

18)
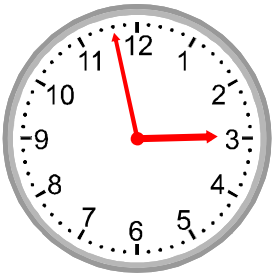
2:58

19)
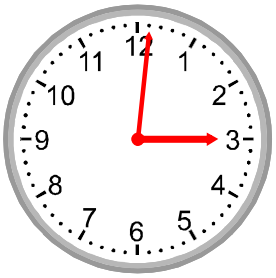
3:01

20)
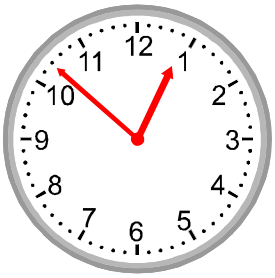
12:52

21)
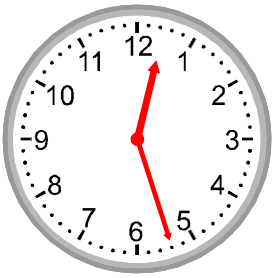
12:27

22)
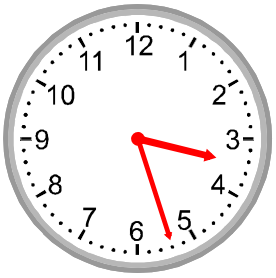
3:27

23)
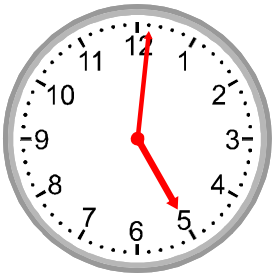
5:01

24)
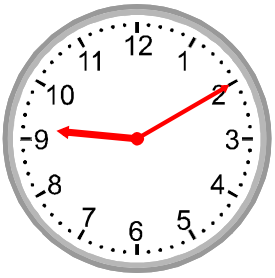
9:10