Write the time for each clock in 24 hour format (eg. 12:00)

1)
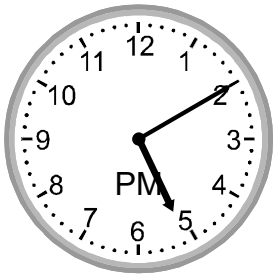

2)
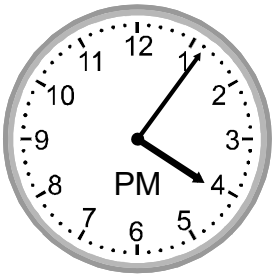

3)
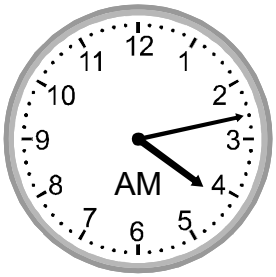

4)
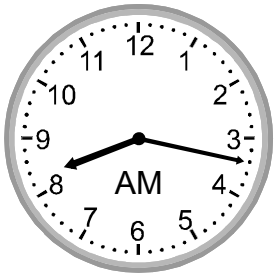

5)
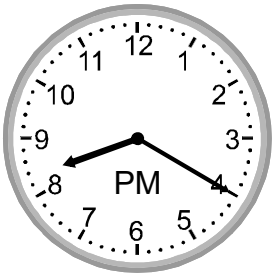

6)
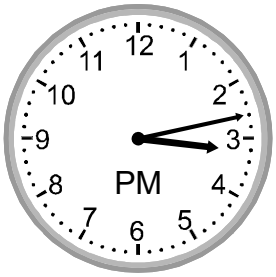

7)
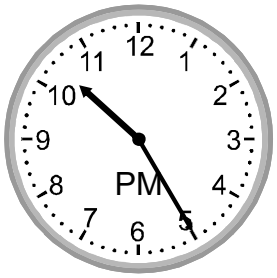

8)
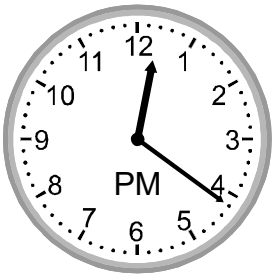

9)
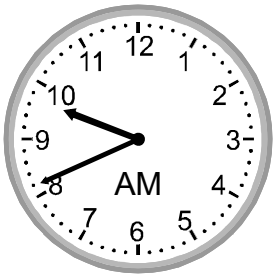

10)
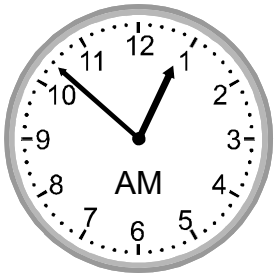

11)
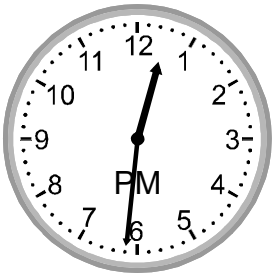

12)
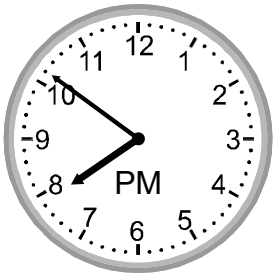

Draw in the hour and minute hands for each clock in 24 hour format (eg. 12:00)

13) 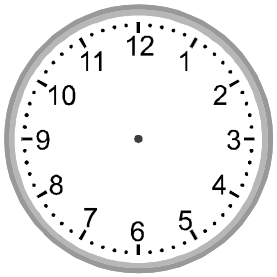

05:00

14) 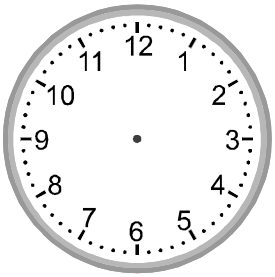

19:33

15) 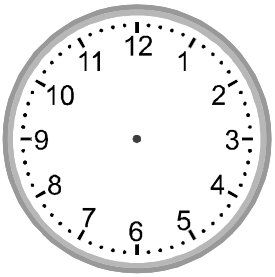

16:06

16) 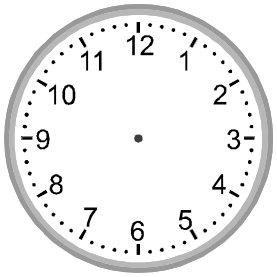

04:55

17) 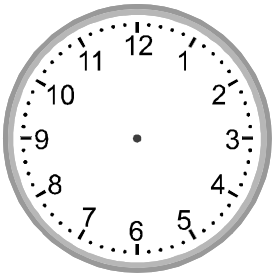

22:54

18) 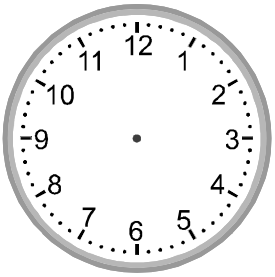

05:45

19) 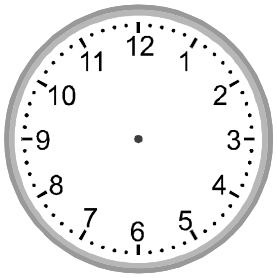

23:40

20) 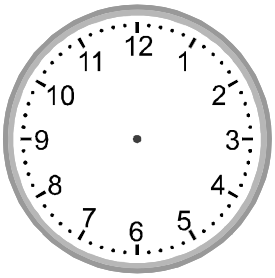

15:24

21) 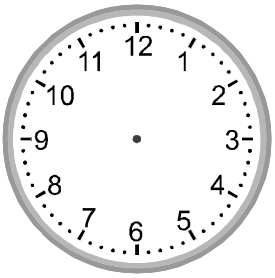

05:13

22) 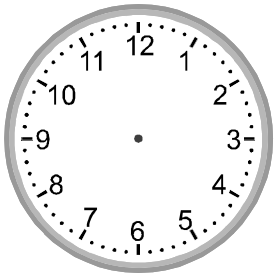

07:59

23) 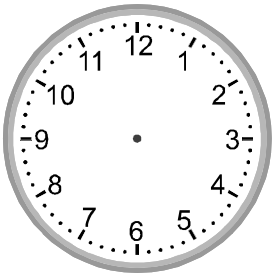

23:37

24) 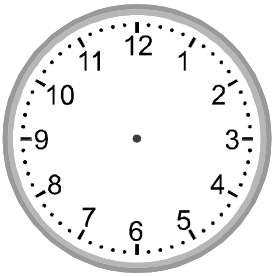

13:21