Shade the fraction.

1) 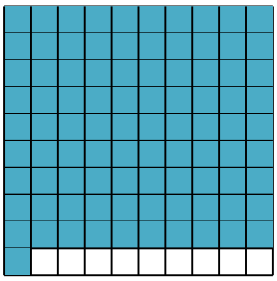 = ____

2) 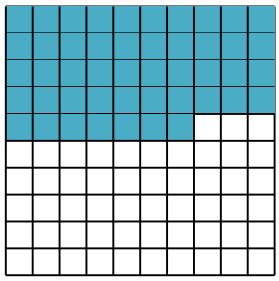 = ____

3) 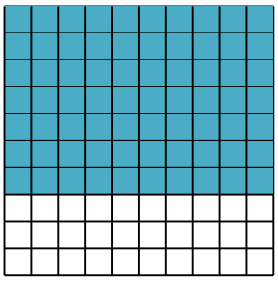 = ____

4) 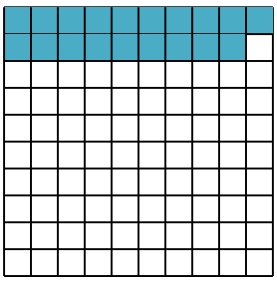 = ____

5) 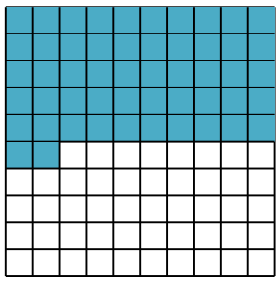 = ____

6) 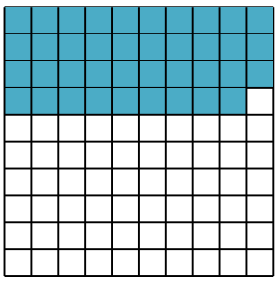 = ____

7) 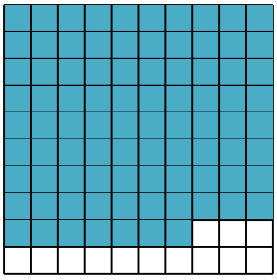 = ____

8) 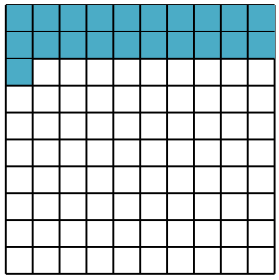 = ____

9) 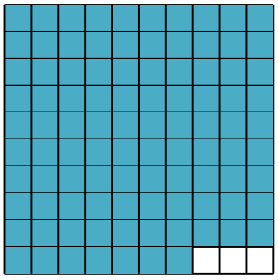 = ____

10) 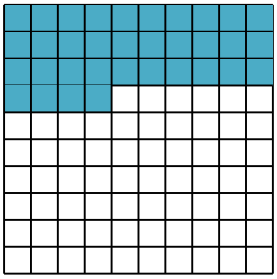 = ____

11) 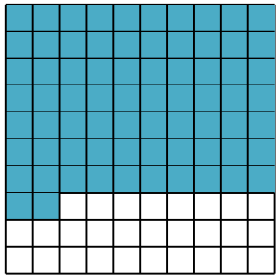 = ____

12) 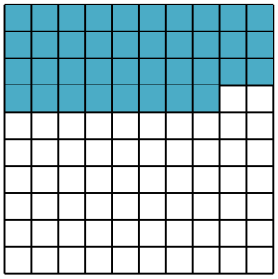 = ____

13) 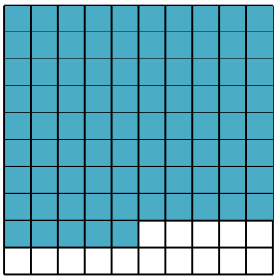 = ____

14) 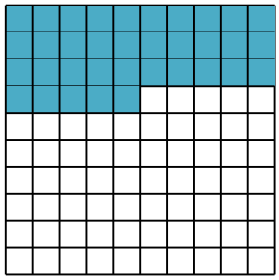 = ____

15) 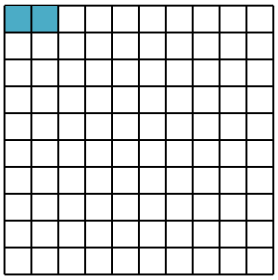 = ____

Color the fraction.

16) 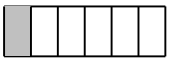 = _____

17) 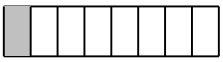 = _____

18) 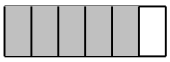 = _____

19) 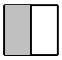 = _____

20) 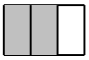 = _____

21) 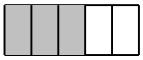 = _____

22) 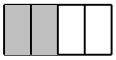 = _____

23) 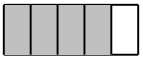 = _____

24) 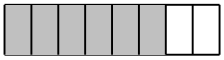 = _____

25) 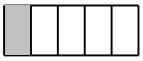 = _____

Shade the fraction.

26) 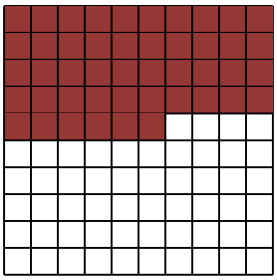 = ____

27) 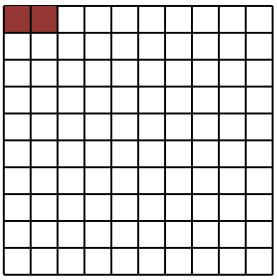 = ____

28) 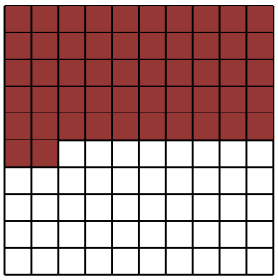 = ____

29) 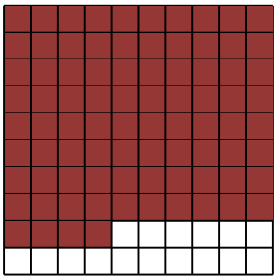 = ____

30) 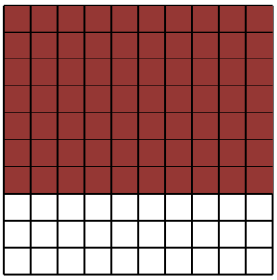 = ____

31) 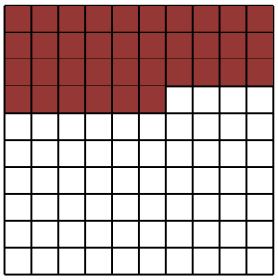 = ____

32) 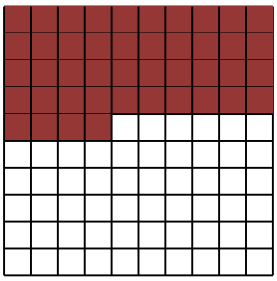 = ____

33) 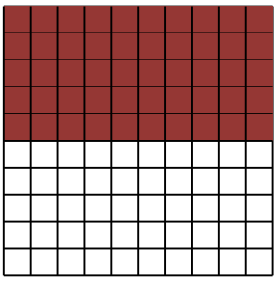 = ____

34) 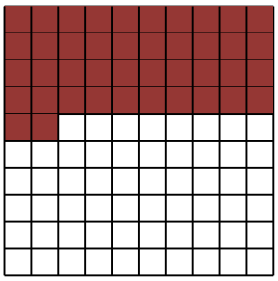 = ____

35) 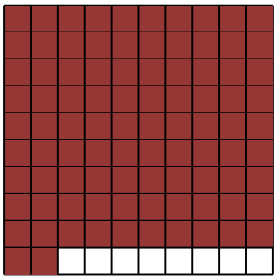 = ____

36) 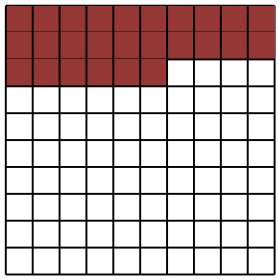 = ____

37) 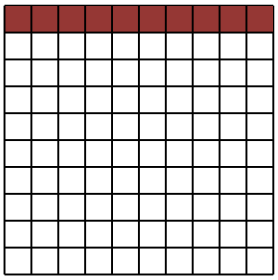 = ____

38) 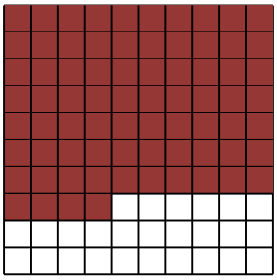 = ____

39) 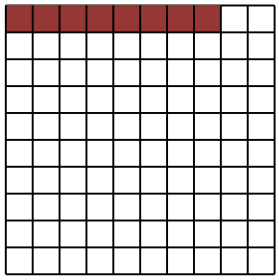 = ____

40) 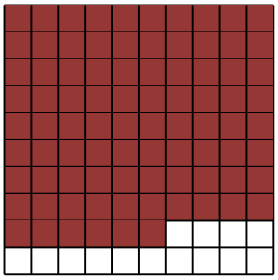 = ____

Shade the fraction. Fractions are written in the lowest form.

41) 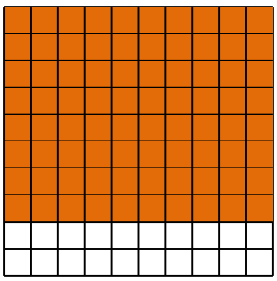 = ____

42) 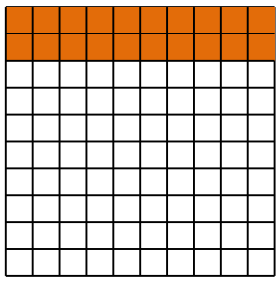 = ____

43) 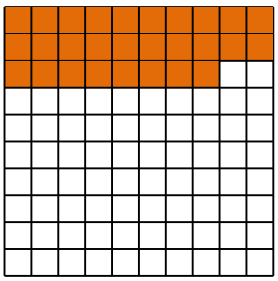 = ____

44) 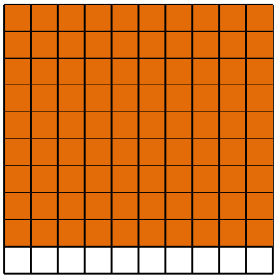 = ____

45) 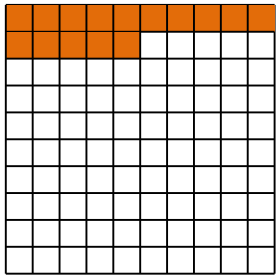 = ____

46) 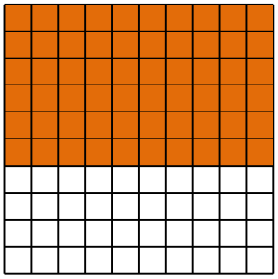 = ____

47) 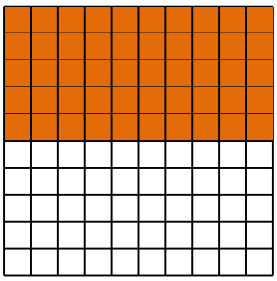 = ____

48) 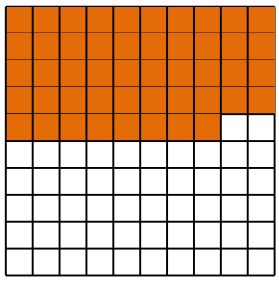 = ____

49) 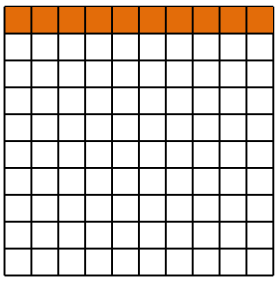 = ____

50) 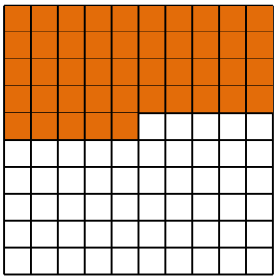 = ____

51) 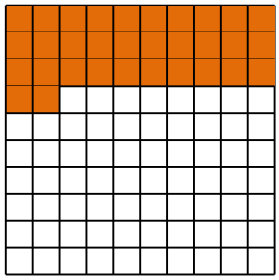 = ____

52) 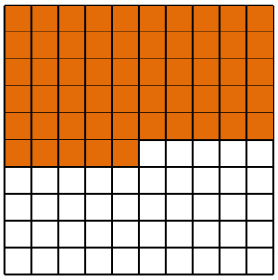 = ____

53) 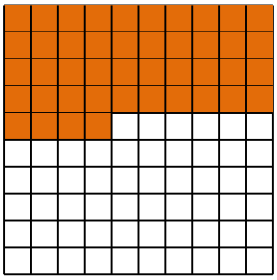 = ____

54) 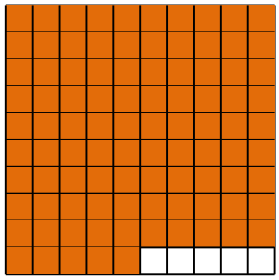 = ____

55) 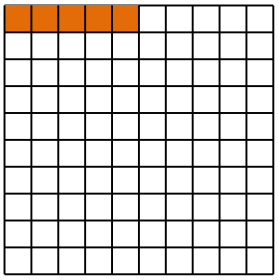 = ____

Shade the fraction. Fractions are written in the lowest form.

56) 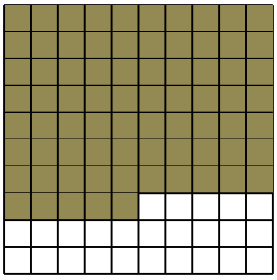 = ____

57) 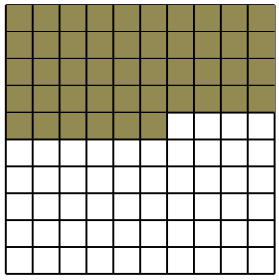 = ____

58) 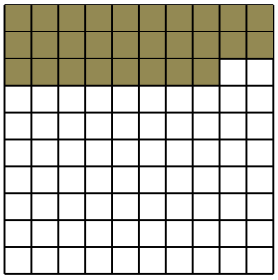 = ____

59) 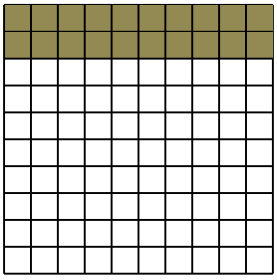 = ____

60) 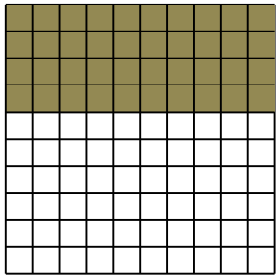 = ____

61) 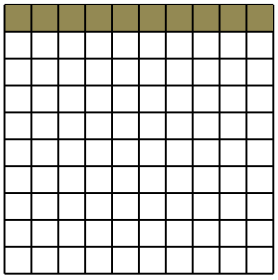 = ____

62) 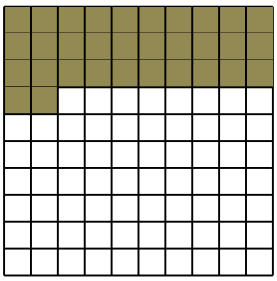 = ____

63) 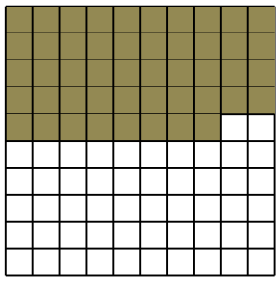 = ____

64) 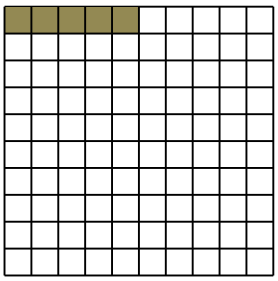 = ____

65) 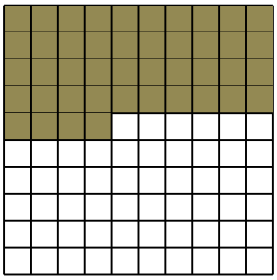 = ____

66) 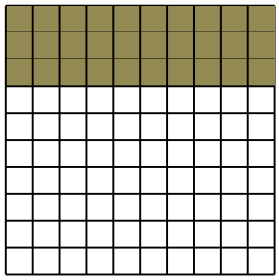 = ____

67) 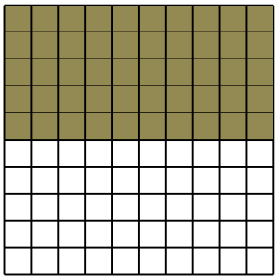 = ____

68) 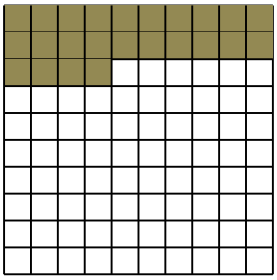 = ____

69) 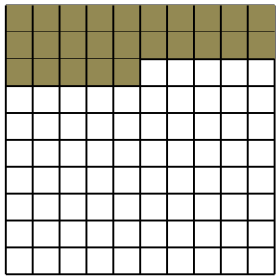 = ____

70) 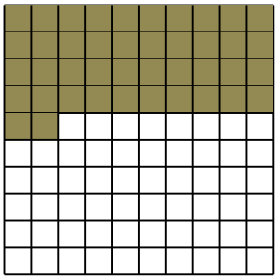 = ____